2021 State Forestry Map Exam Hindustan, IN Quadrangle

1. What describes best the 40 acre parcel labeled “State Forest” in S29, T10N, R1E?
   A. SE1/4 of SW1/4, S29, T10N, R1E
   B. NW1/4, S29, T10N, R1E
   C. NW1/4 of SW 1/4, S29, T10N, R1E
   D. SW1/4 of NW1/4, S29, T10N, R1E

2. What describes best the 120 acre parcel labeled “Morgan-Monroe State Forest” in S33, T10N, R1E?
   A. W1/2 and NE1/4, S33, T10N, R1E
   B. N1/2 and SW1/4 of SE1/4, S33, T10N, R1E
   C. W1/2 and NE1/4 of SE1/4, S33, T10N, R1E
   D. Both B and C are correct

3. What describes best the 80 acre parcel labeled “Morgan-Monroe State Forest” in S32, T10N, R1E?
   A. NW1/4 of NE1/4, S 32, T10N, R1E
   B. NE1/4 of NW1/4, S32, T10N, R1E
   C. NE1/4 of NW1/4 and NW1/4 of NE1/4, S32, T1N, R1E
   D. NW1/4 of NE1/4 and NE1/4 of NW1/4, S32, T10N, R1E

4. Which of the following illustrations indicate the correct way these creeks flow?

A. 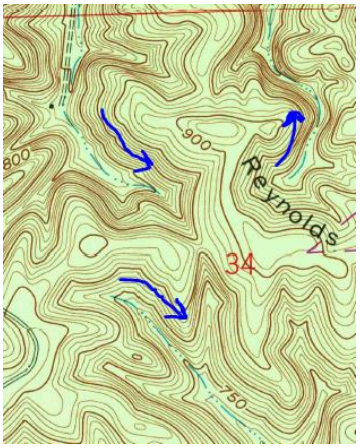

B. 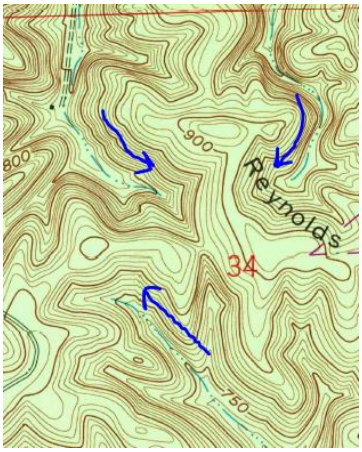

C. 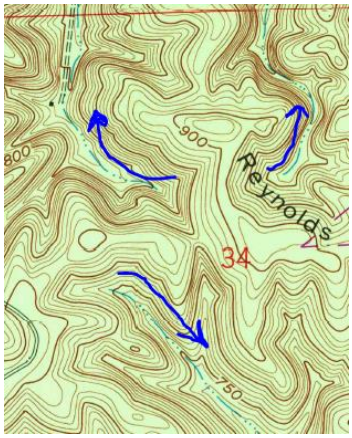

   D. None of these are correct

5. What is the spillways elevation at Lake Lemon?
   A. 600
   B. 620
   C. 630
   D. 65

6. How far would you have to drive North on State Highway 37 to reach Indianapolis?
   A. 1.2 miles
   B. 1.5 miles
   C. 14 miles
   D. 32 miles

7. What Township and Range is the town of Hindustan located?
   A. T10N, R1E
   B. T10N, R1W
   C. T11N, R1W
   D. T11N, R1E

8. What road dissects S35, T11N, R1E
   A. Downey Road
   B. North Shore Drive
   C. Anderson Road
   D. Peters Main

9.

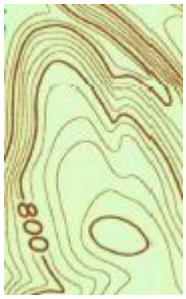

What is the elevation at the top of this hill

   A. 750
   B. 800
   C. 850
   D. 900

10.

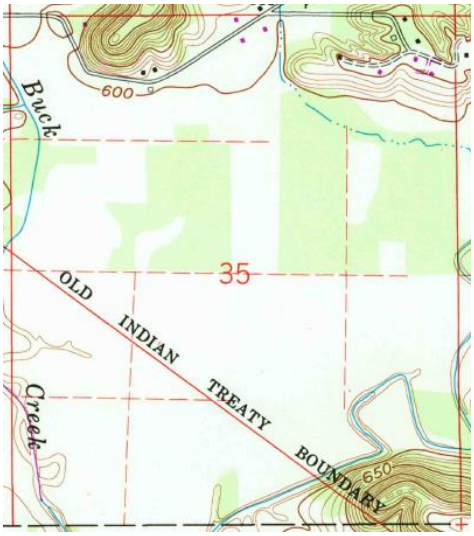

What type of vegetation does the light green shaded areas in this section indicate?

A. Orchards
B. Shrublands
C. Woodlands
D. Croplands

11.

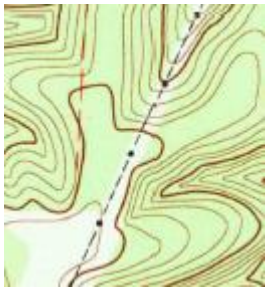

What does this dashed line with dots indicate?

A. Power transmission line with poles
B. Power transmission towers
C. Telephone line
D. Underground pipeline

12.

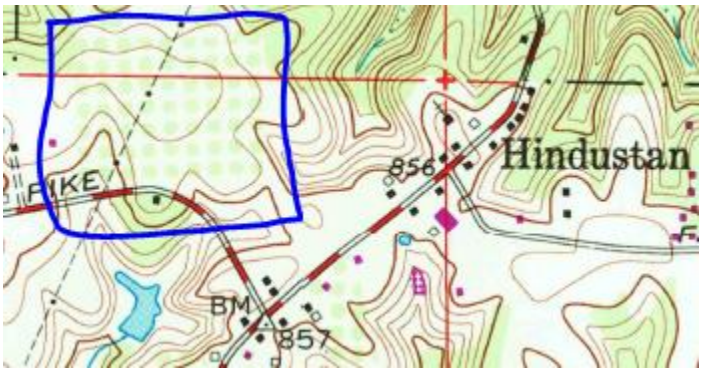

What type of vegetation does the green dotted areas west of Hindustan indicate?

A. Orchards
B. Vineyards
C. Woodlands
D. Shrublands

13.

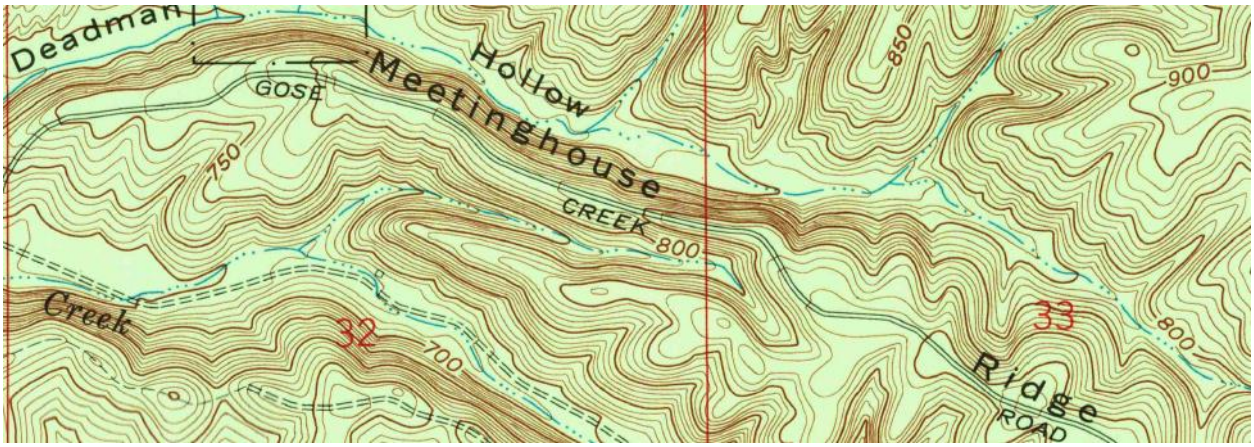

If you were driving down Gose Creek Road travelling West, what would the terrain look like on your right-hand side as you drove through S32?

A. Moderately Flat
B. Slightly hilly
C. Extremely Flat
D. Extremely Steep

14.

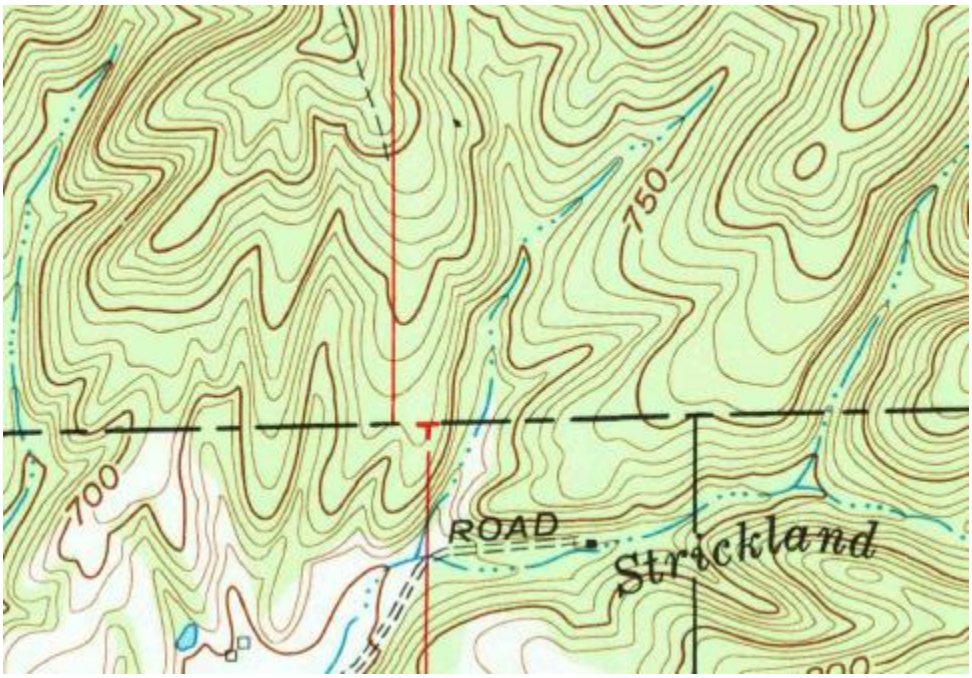

What type of boundary is the baseline?

A. State borderline
B. County/Parish borderline
C. Civil township borderline
D. State forest/state park borderline

15. What county does Yellow Wood State Forest reside in S1, T10N, R1E?
    A. Morgan
    B. Monroe
    C. Brown
    D. Jackson

16.

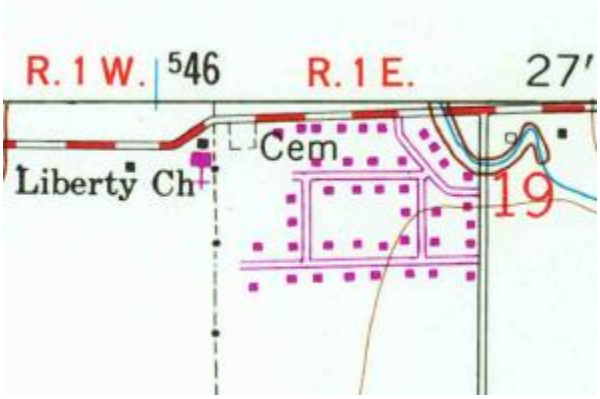

Why is this neighborhood and the Liberty Church symbol shown in purple?

A. Because it is from revised aerial photographs from 1977
B. Because it is from original aerial photographs from 1939
C. Because it is from revised aerial photographs from 1961
D. Because it is from architectural plans drawn up in 1980

17.

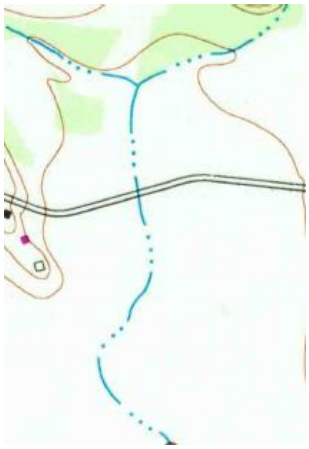

What type of waterway is this?

A. Perennial river
B. Perennial stream
C. Intermittent river
D. Intermittent stream

18.

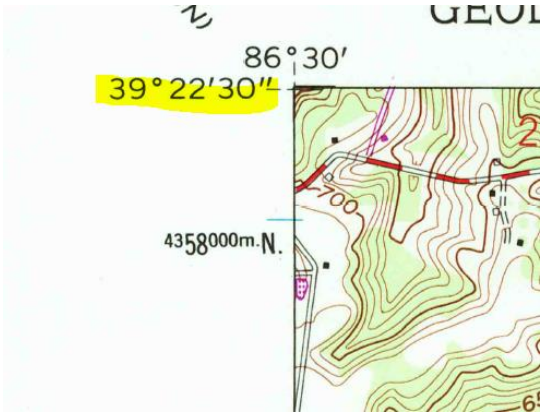

Highlighted is this maps latitude located in the top left corner. It is used to measure what?

A. North and South distances from the equator
B. East and west distances from the Prime Meridian
C. North and South Distances from the poles
D. East and West distances from the equator

19. According to the scale, what does one inch on this map equal?
    A. 24,000 inches
    B. 24,000 meters
    C. 24,000 feet
    D. 24,000 miles

20.

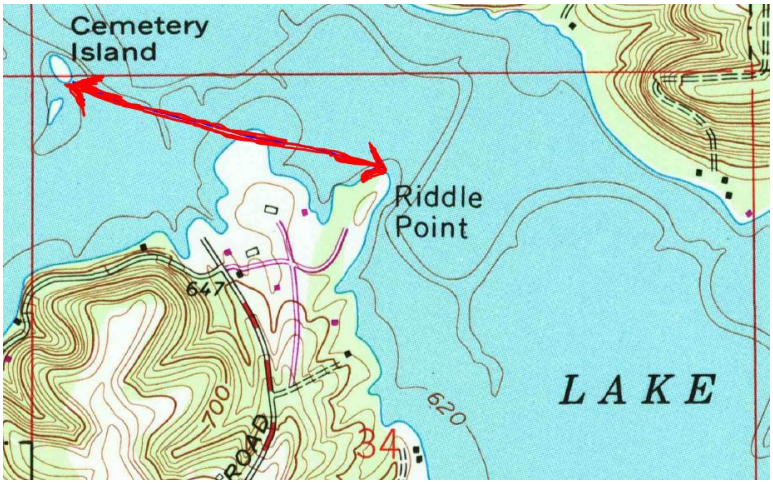

About how far is it from cemetery island to riddle point?

    A. About ¼ of a mile
    B. About ½ of a mile
    C. About ¾ of a mile
    D. About 1 mile

KEY

1C

2D

3D

4C

5C

6D

7B

8A

9C

10C

11A

12A

13D

14B

15C

16A

17D

18A

19A

20B